BHASHYAM BLOOMS SCHOOL

BHASHYAM BROOKS THE FORMULA SCHOOL

BASIC WORKSHEET- 9

Grade - I

Sub: Mathematics Answer Key **29th April 2020**

***I.**

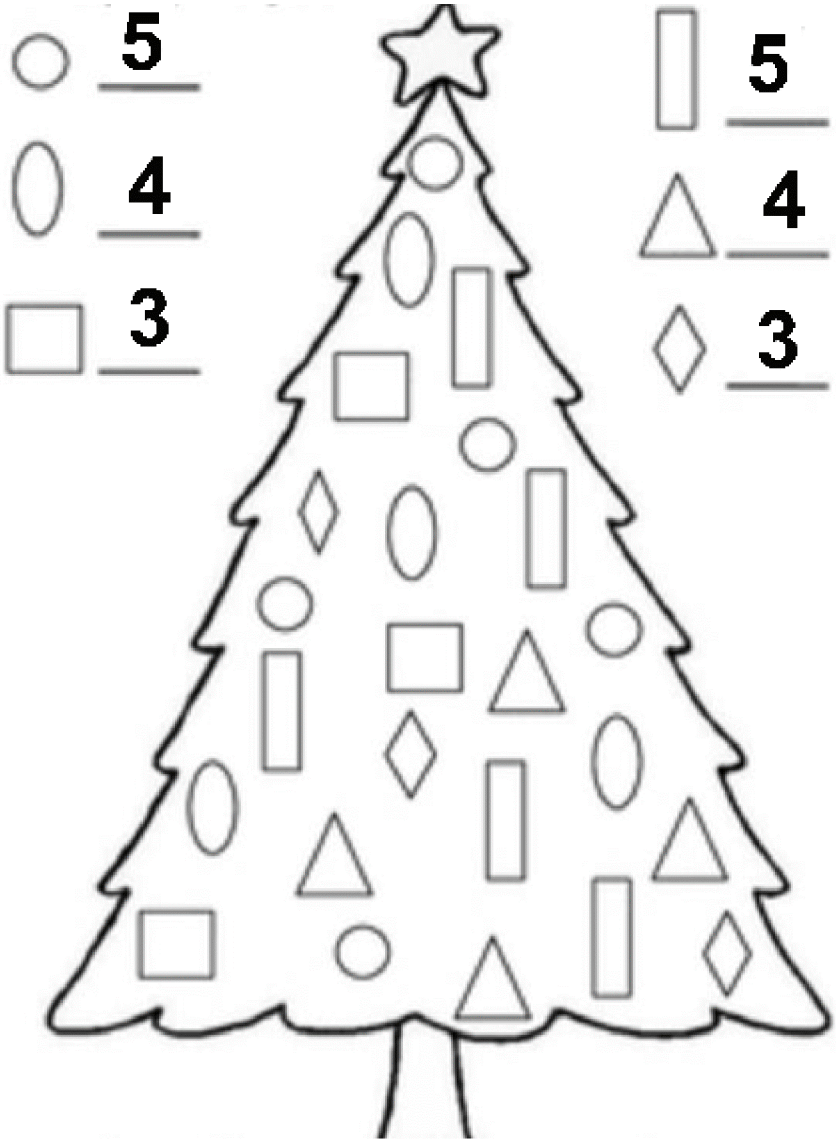

How many shapes do you see?*

II. Label each shape and draw related to real life object.

Shape	Name of the shape	Draw the object
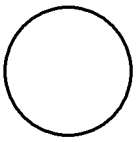	***Circle***	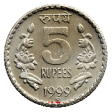
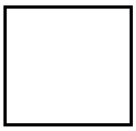	***Square***	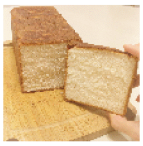
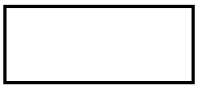	***Rectangle***	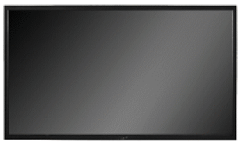
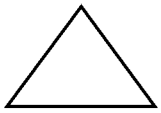	***Triangle***	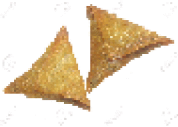
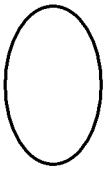	***Oval***	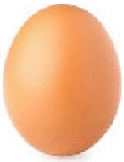

***III.**

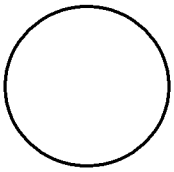

Write how many sides and corners.*

No sides

No corners

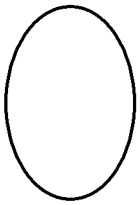

No sides

No corners

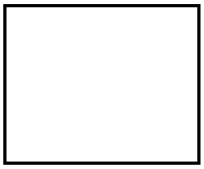

4 sides

4corners

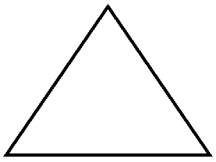

3 sides

3 corners

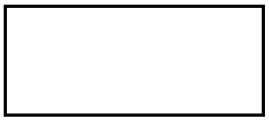

4 sides

4corners